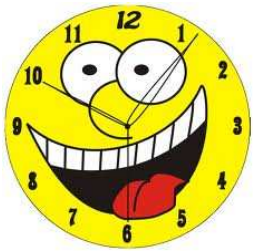

What's the Time Room 3/4B? (Sheet 1)

Write the times on the clock face.

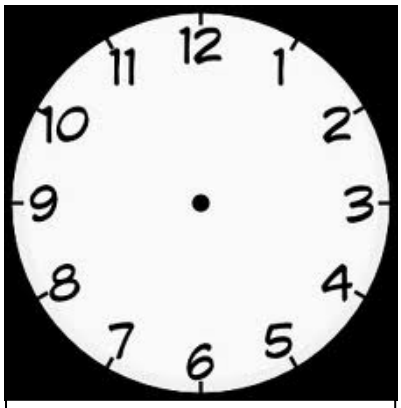

3 O'Clock

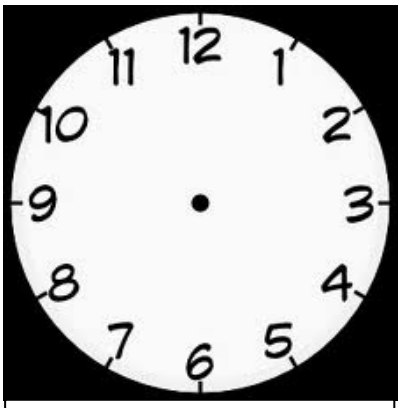

Half past 2

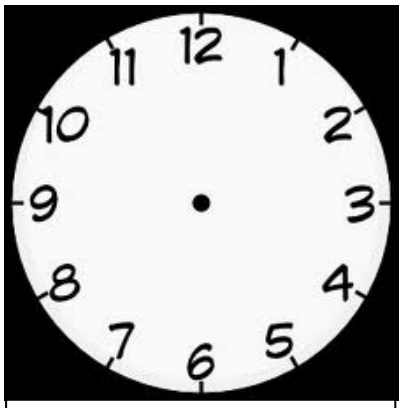

5 O'Clock

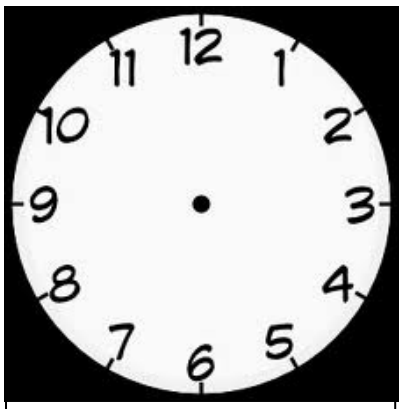

Half past 9

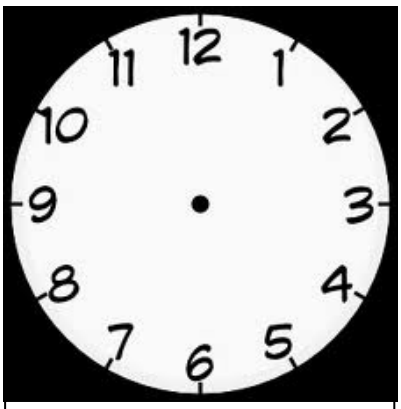

6 O'Clock

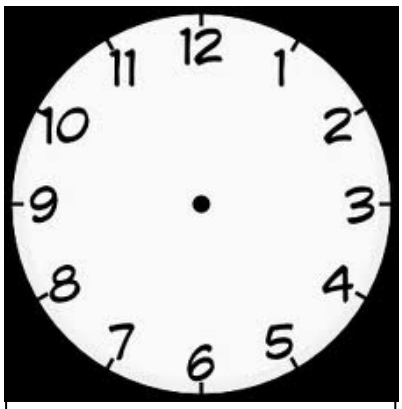

Half past 8

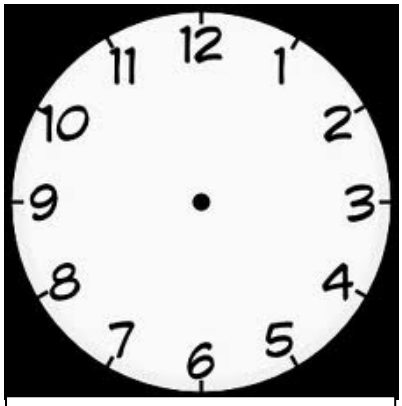

10 O'Clock

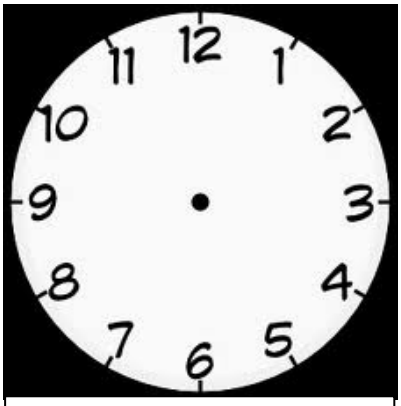

Half past 5

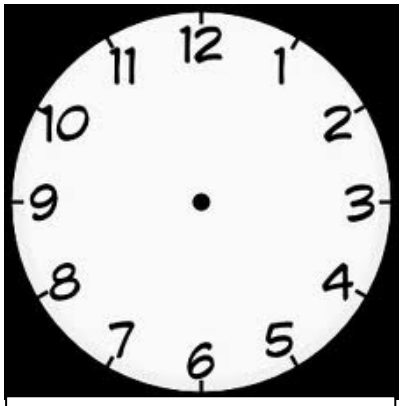

Hometime

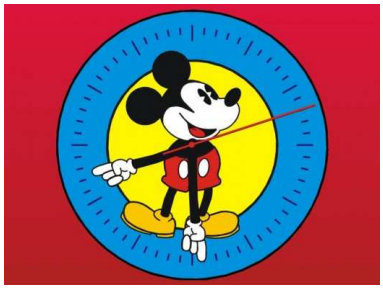

What's the Time in NZ, Room 3/4B? (Sheet 2)

Write the times on the clock face.

Remember NZ is 2 hours behind AU

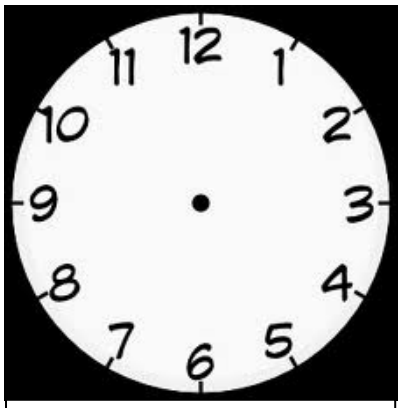

3 O'Clock

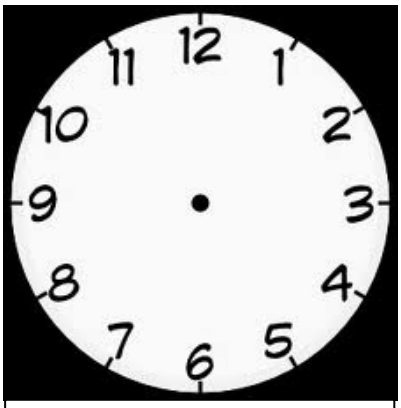

Half past 3

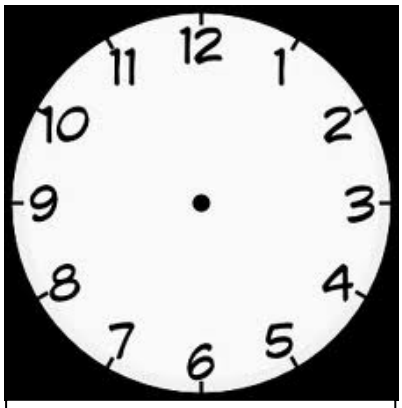

9 O'Clock

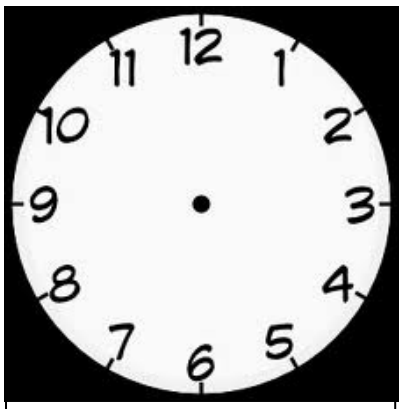

Half past 9

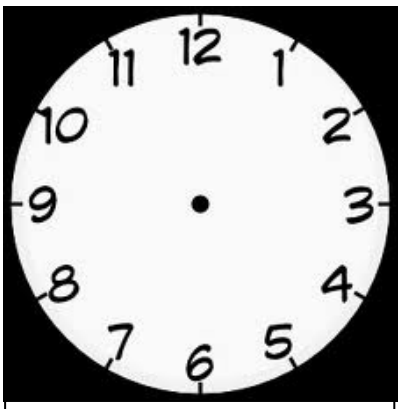

10 O'Clock

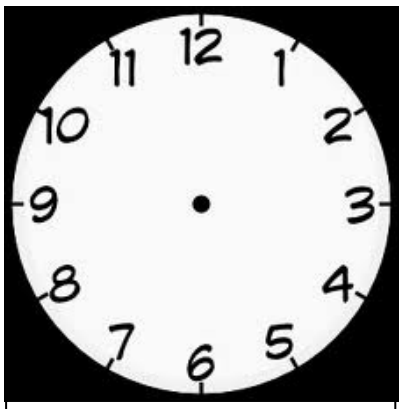

Half past 2

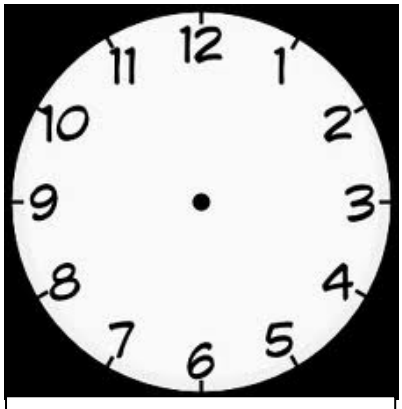

4 O'Clock

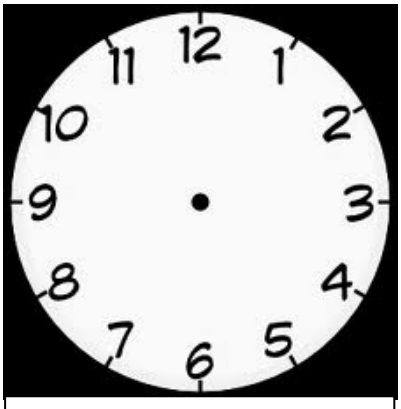

Half past 4

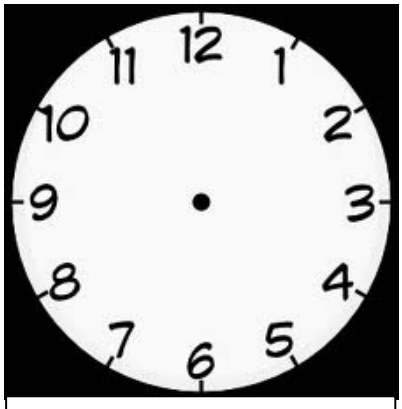

Midnight

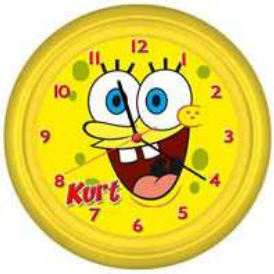

What's the Time Room 3/4B? (Sheet 3)

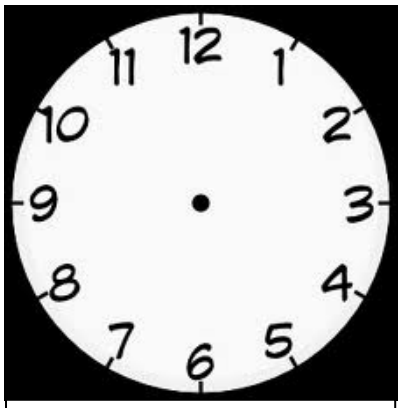

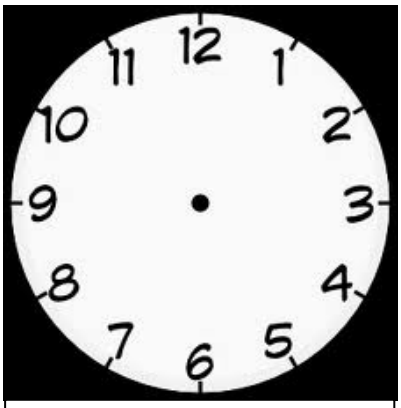

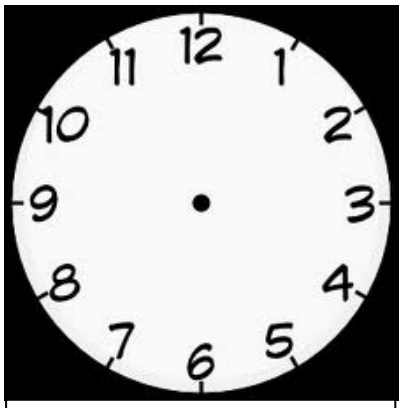

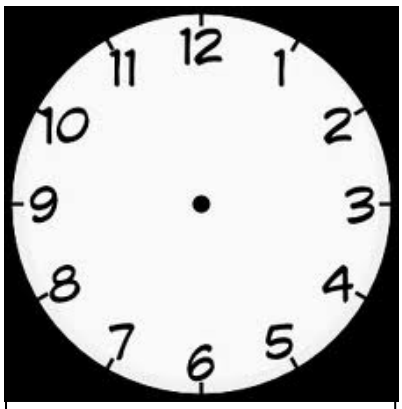

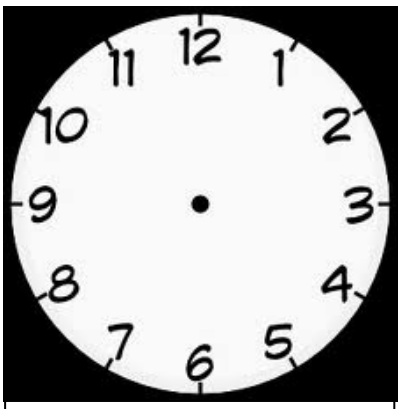

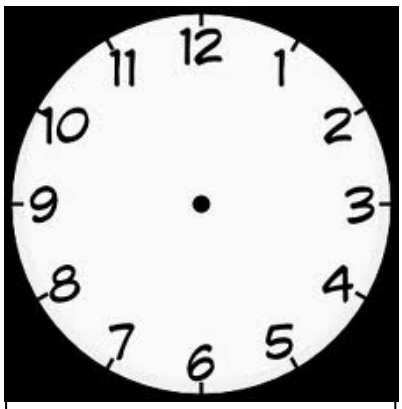

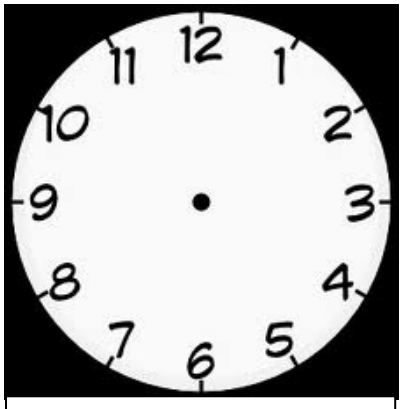

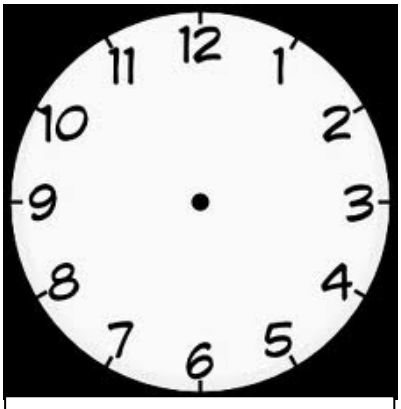

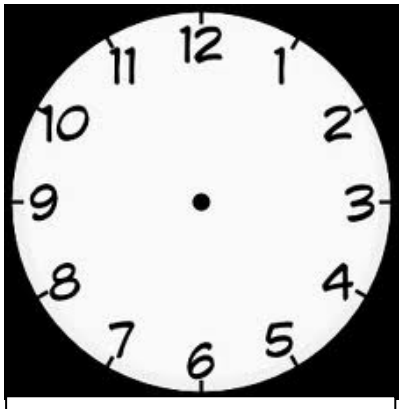

What does the time on the clock face show?